Kreismuster zeichnen

zu Heft 4, S. 5
zu Buch, S. 97

1 Setze die Muster mit dem Zirkel fort und male sie an.

a

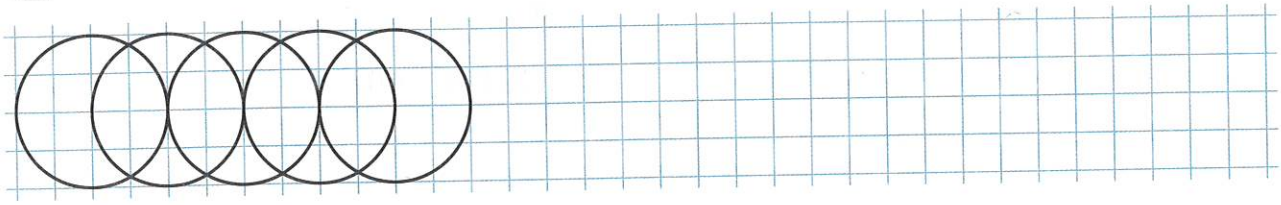

b

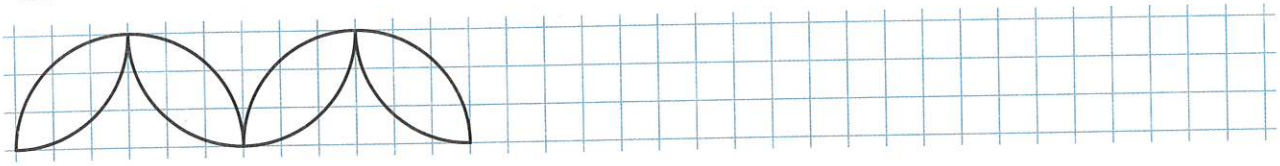

c

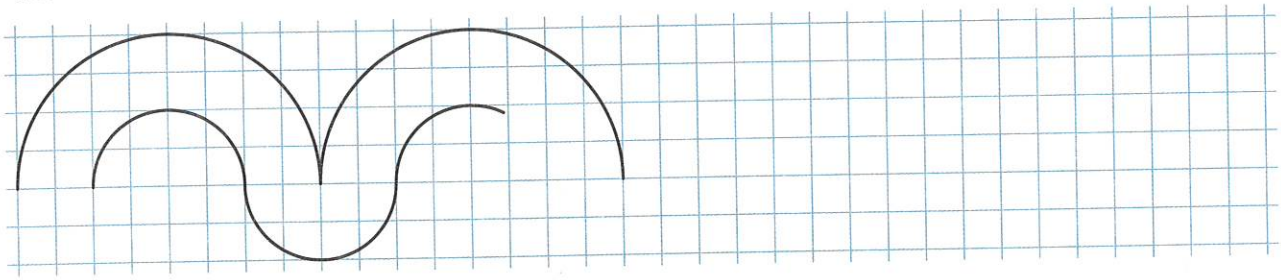

2 Zeichne die Muster mit dem Zirkel. Male sie an.

a

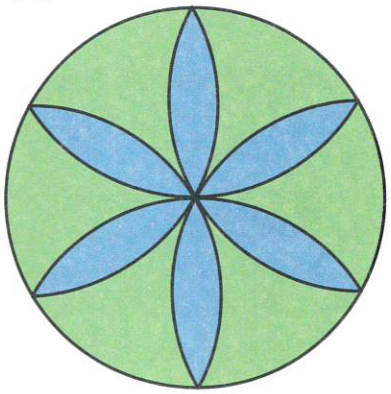

b

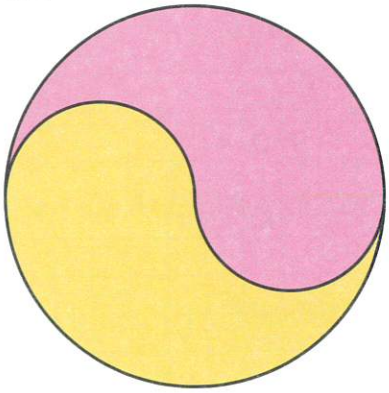

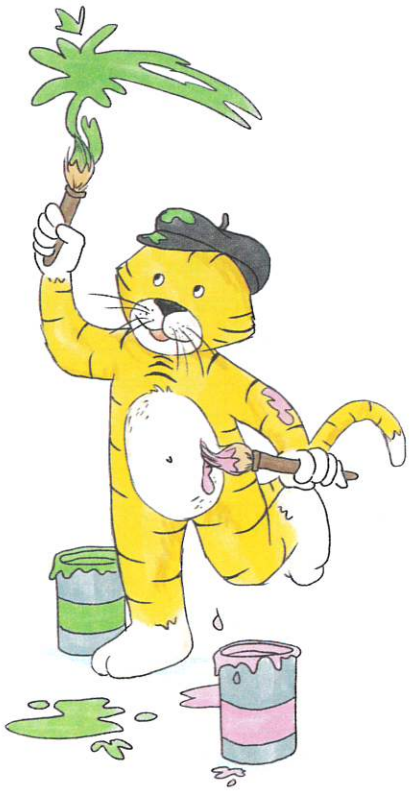

Mit dem Zirkel zeichnen

zu Heft 4, S. 4
zu Buch, S. 96

1 Zeichne Kreise mit dem Radius r.

a r = 2 cm

b r = 2,4 cm

2 Zeichne Kreise mit dem Durchmesser d.

a d = 5 cm

b d = 4,2 cm

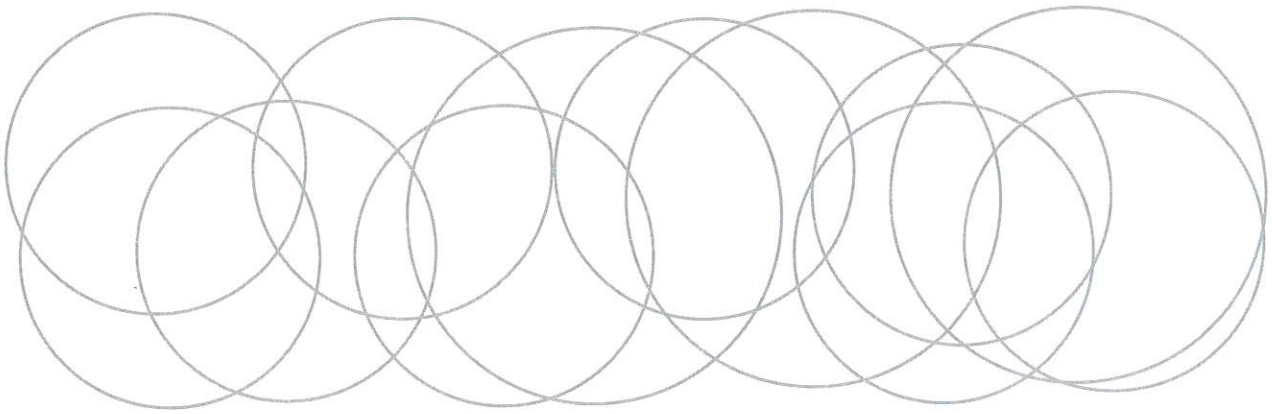

3 Spure die Kreise farbig nach: Durchmesser 4 cm rot, Durchmesser 5 cm blau.
Wie viele Kreise sind es jeweils?

____ Kreise mit d = 4 cm ____ Kreise mit d = 5 cm